Name_____ Pre-Lab: Plant Structure and Growth

1. Explain the difference between determinate and indeterminate growth. What regions in plants have the perpetual embryonic tissue that allows for continuous growth?

2. What is an epiphytic plant?

3.

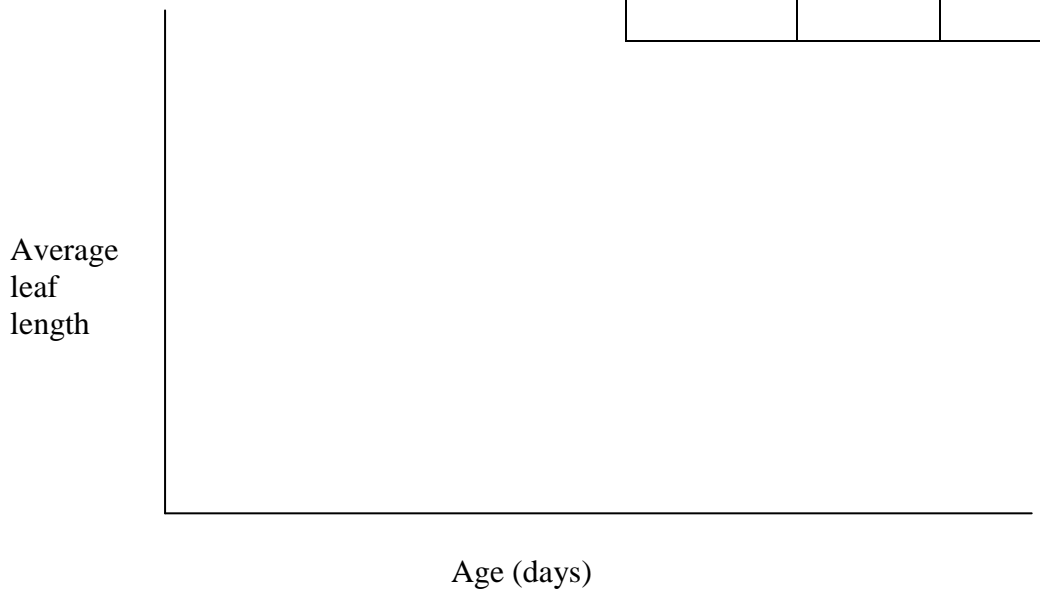

Graph the average leaf length with age. Put the values in the appropriate space on the axes. Connect the data points with a line.

Length (mm)			Age (days)
Leaf 1	Leaf 2	Leaf 3	
5.0	4.0	3.0	0.5
4.0	4.0	4.0	3
6.0	11.0	11.0	7
98.0	83.0	92.0	14
121.5	148.5	137.5	21
143.5	139.0	136.0	28

Plant Structure and Growth

Purpose

Dissect and examine seed structure
Distinguish between determinate and indeterminate growth
Observe the localization of cell growth in pea root tips
Compare development of moncot and eudicot plants
Communicate observations graphically

Introduction

From zygote to mature form, a plant develops through a series of changes involving both **growth** and **differentiation**. For any organism, the term growth refers to quantitative and irreversible changes that take place during the life cycle. (What is the fundamental process of growth in plants?) Differentiation applies to qualitative differences between cells, tissues, and organs that occur during the process of development.

A very young plant embryo consists of a spherical mass of rapidly dividing cells. However, when the embryo reaches a certain size, cell division becomes restricted to a few regions of the embryo, such as shoot and root meristems. Within an embryo, development proceeds by predictable and sequential steps that lead ultimately to the normal growth and development of the plant.

A significant difference between plants and most animals is that plants have **indeterminate growth** while animals have **determinate growth**. Animals grow during a juvenile period until the adult form is reached and growth ceases. Cells are replenished and energy is generated by the organism but its size is limited. Plants, however, can grow in size throughout their lifespan. Regions in stems and roots have perpetually embryonic tissues called **apical meristems** and this is where primary growth occurs. Secondary growth appears in **lateral meristems** which causes thickness in woody plants. Certain parts of plants have determinate growth such as leaves, flowers and fruit.

There are 4 parts to today's lab and a related assignment to be handed in:

1 – Dissection – bean seed observe early growth stages
2 – Dissection –corn kernal observe early growth stages
3 – Localization of Plant Growth – measure growth in pea roots
4 – Determinate Growth – measure bean leaves of various ages

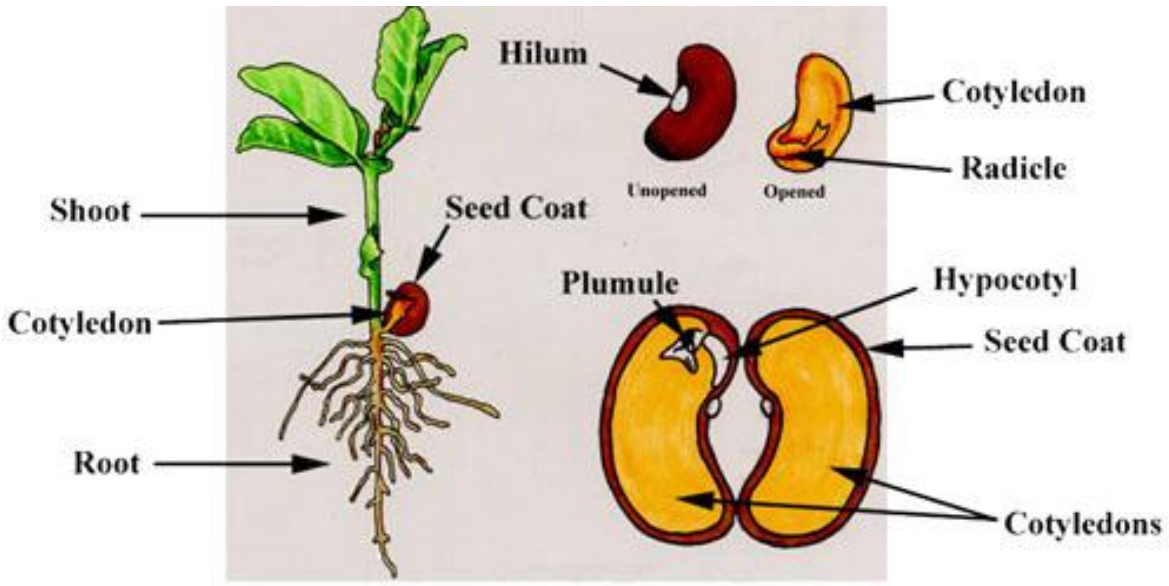

Cotyledons

Procedure

1.

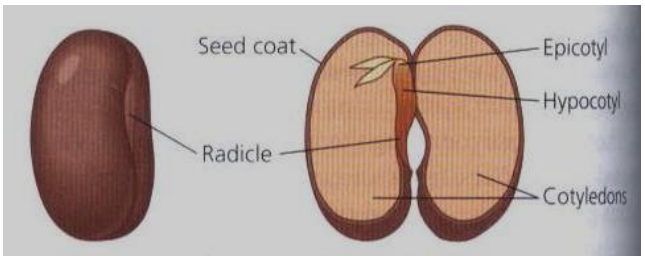

Structure of Bean Seeds and Corn Kernel
   Obtain 2 or 3 soaked bean seeds and corn kernel. Observe the scar on the seed coat, the **hilum**, where the seed was attached to the wall of the pod. Beside the hilum there is a small opening, the **micropyle**, through which the pollen tube enters the ovule. Remove the seed coat (testa) and notice the number of **cotyledons**. The embryonic axis lies between the two cotyledons. Locate the **hypocotyl** with the **plumule** (the parts that develop into the shoot and the first foliar leaves, respectively) and the **radicle** (the region that becomes the primary root). Sketch the bean seed and corn kernel and label the parts in bold above. Use the dissecting microscope to get a closer view. Save these beans to use later in Part 3.

Common garden bean, a eudicot with thick cotyledons. The fleshy cotyledons store food absorbed from the endosperm before the seed germinates.

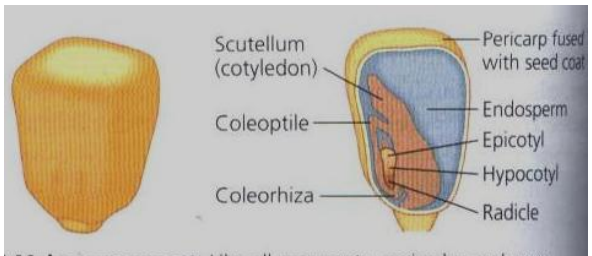

Maize, a monocot. Like all monocots, maize has only one cotyledon. Maize and other grasses have a large cotyledon called a scutellum. The rudimentary shoot is sheathed in a structure called the coleoptile, and the coleorhiza covers the young root.

2.

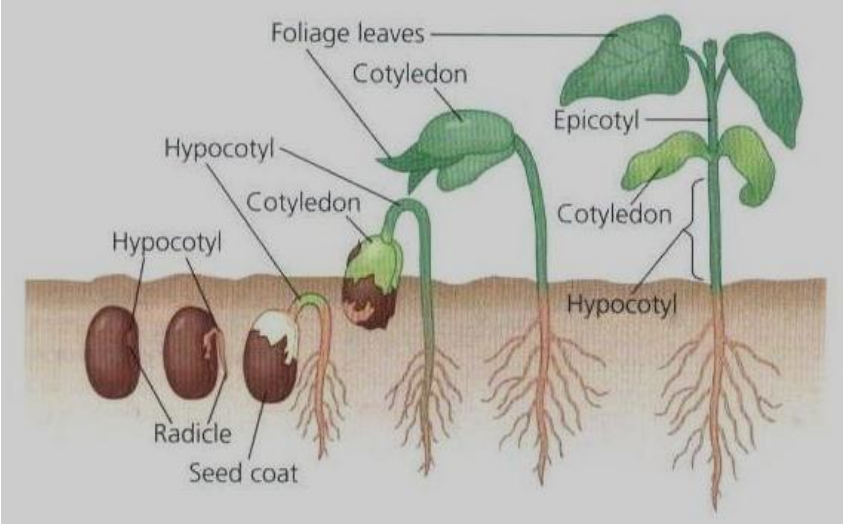

Early growth of monocots and eudicots; look at series of germination bean and corn plants. Answer the following questions for both corn and bean growth:

a. Which part emerges first?

Corn_____ Bean _____

b. How does early growth differ between the two plants?

(a) Common garden bean. In common garden beans, straightening of a hook in the hypocotyl pulls the cotyledons from the soil.

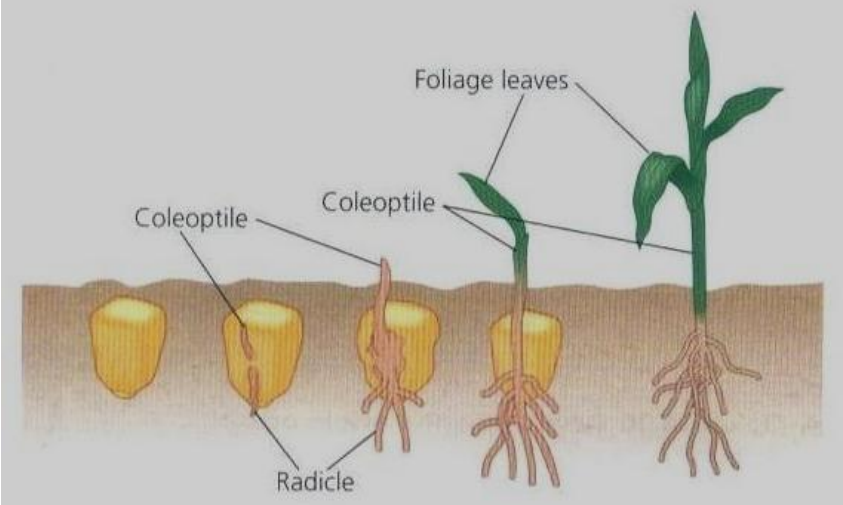

(b) Maize. In maize and other grasses, the shoot grows straight up through the tube of the coleoptile.

3. Indeterminate Growth – Pea Root Tips - Localization of Growth

A. In the previous lab you marked the last centimeter of 6 pea root tips at 1 millimeter intervals. Today you will open your growth chamber, observe the ink marks and measure the distance between each millimeter mark after 2 days growth. If any of the ink marks cannot be seen on a root tip and you know which marks are missing, you can list the interval distances that you know and leave blank the ones that are missing. Calculate the average length of growth for each interval, adjusting the total number of seeds you divide by if there are missing values in that column. Record your data in a tabular form (below) and graph the results with the root tip intervals on the X-axis and the average root tip growth on the Y-axis.

Root Tip Growth (mm)

	Intervals									
Root number	1	2	3	4	5	6	7	8	9	10
1										
2										
3										
4										
5										
6										
Average										

Is growth in the pea root tip consistent throughout the length of the root or more pronounced in one area? What is that one area called (hint: see section 3B)?

3 B. Examine a prepared slide of a longitudinal section through an onion root tip. The nuclei in these cells are stained dark and chromosomes in the nuclei can be seen in various stages of mitosis (use the 40x lens to see this). Where mitosis is occurring constantly, new cells are being produced. This is the apical meristem. The root cap covers and protects the apical meristem from the soil. These cells are relatively larger and have less mitosis taking place. Behind the apical meristem is the zone of elongation. Here mitosis slows and the cells lengthen. Behind the zone of elongation is the zone of differentiation. Here cells specialize their structure and function becoming root hairs, transporting tissue cells and other types of cells. Make a labeled sketch below that includes the following: root cap, apical meristem, zone of cell elongation and zone of cell differentiation. Show different phases of mitosis in the apical meristem cells.

4. Determinate Growth - Length of Bean Leaves Over Time

Bean leaves grow until they reach their mature size and stop. Cells in these leaves carry on metabolic functions and continue to reproduce but the *size* of the leaf does not increase once it reaches maturity. To observe this characteristic we will measure the length of leaves from bean plants and bean seeds as they develop from a few hours old to a few weeks old.

Procedure

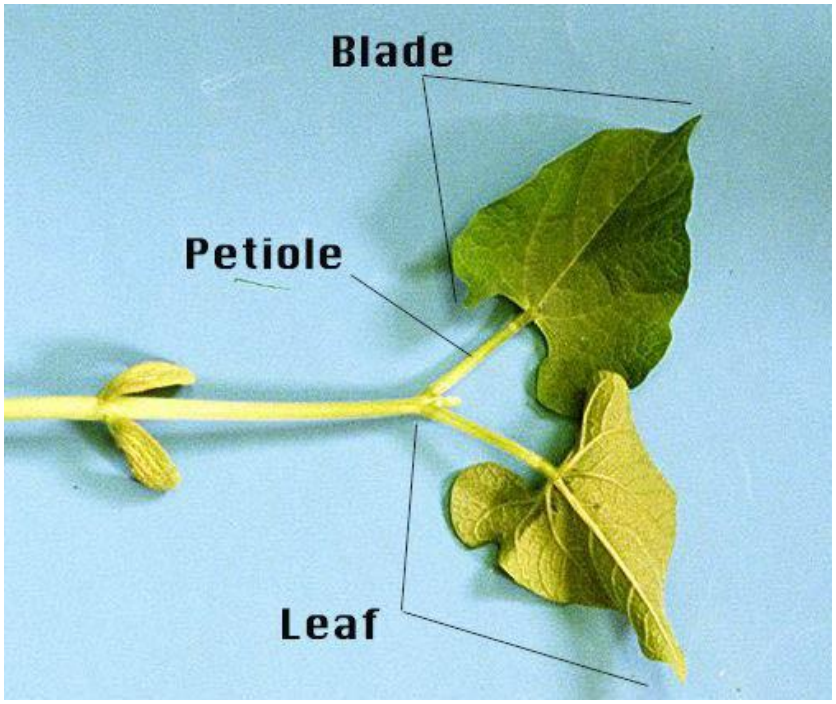

Select three bean seeds that have been soaking in water for several hours. You can reuse the bean seeds that you opened earlier to see the structures in the seeds if the leaves are still intact. Split them open and measure the length of the first foliar embryonic leaves. Record the length in the table below. Measure the length of the first foliar leaves on 3 of the other 2 sets of beans seeds which have been soaking for 1 day and 5 days. Assume that both foliar leaves up to 5 days old are the same length. Measure and take the average of the first two foliar leaves on three plants from each group that were planted on different dates. When measuring leaves, include the length of the petiole and the length of the blade in the total length. List all leaf measurements in the following table. Calculate the age of the plants you are measuring; the day each flat was planted is written on tape on the side of the plant box. Present your data in a graph with the average length of leaf on the y-axis and age of leaves in days on the x-axis as you did in the pre-lab. Why are we averaging the length of 2 leaves on 3 plants? Why not just measure one leaf per plant?

Discuss the nature of the curve obtained. Compare and contrast the growth of roots with the growth of leaves in terms of determinate versus indeterminate growth.

Length of Bean Leaves (mm)

date planted	age (days)	plant 1			plant 2			plant 3			av length all 3 plants
		leaf 1	leaf 2	av plant 1	leaf 1	leaf 2	av plant 2	leaf 1	leaf 2	av plant 3	

Lab assignments: Due next lab is a summary of your observations.
Be sure to complete the following measurements and drawings by the end of lab today. You will need them so you can synthesize and hand in a summary of observations of plant growth to your TA next lab. It is not a formal lab report, but it is a summary of your observations which will include your graphs.
Have the TA check off your raw data and drawings before you leave lab and time permitting draw graphs by hand to go over before you leave lab, to be sure you understand the proper depiction that you will produce and hand in next lab.

Drawings:
labeled dissected seeds
labeled root tip from the prepared slides

Graphs:
root tip length
leaf growth